I NUMERI FINO AL 5

Riscrivi il numero e cerchia di quanti animali si tratta

1

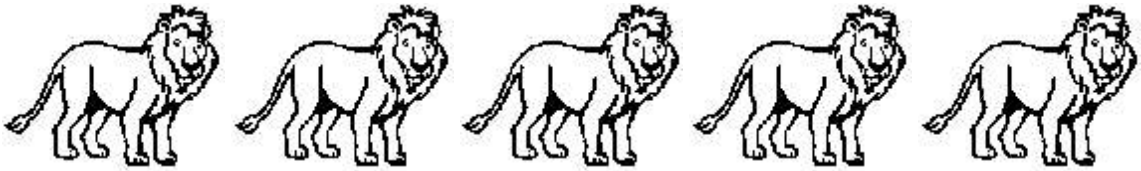

2

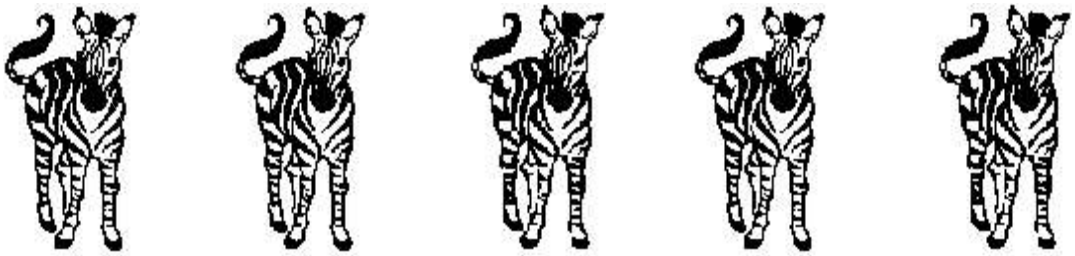

3

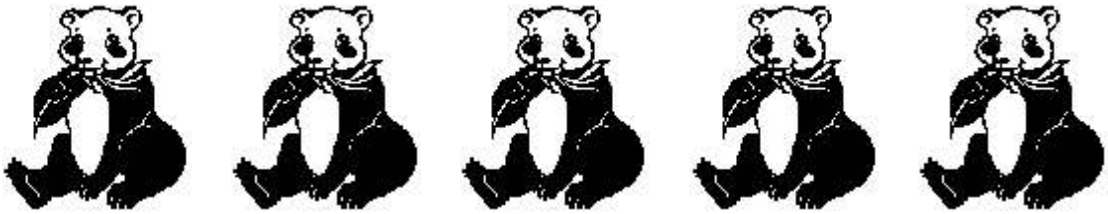

4

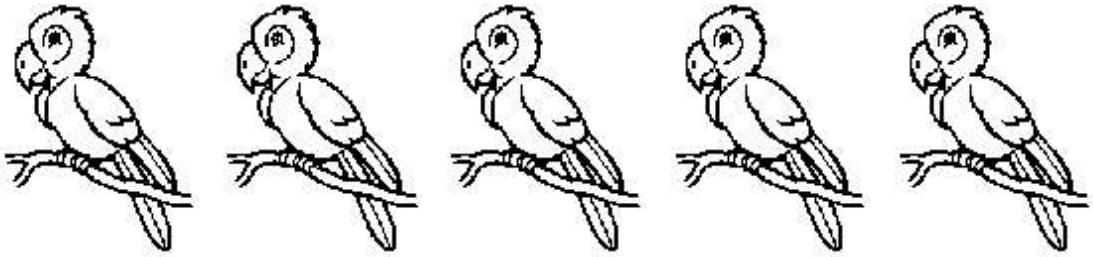

5

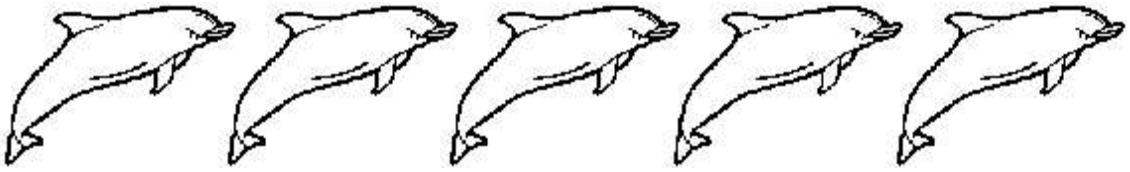

I NUMERI FINO AL 10

Riscrivi il numero e cerchia di quanti animali si tratta

6

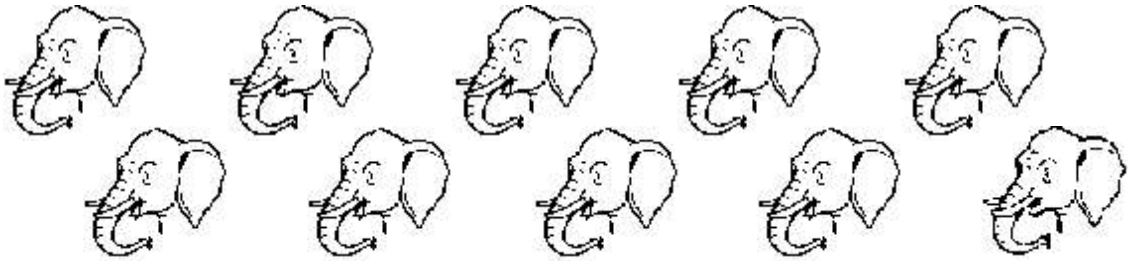

7

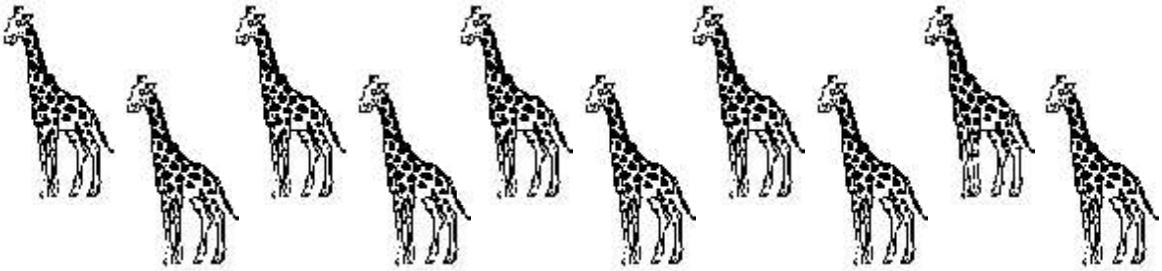

8

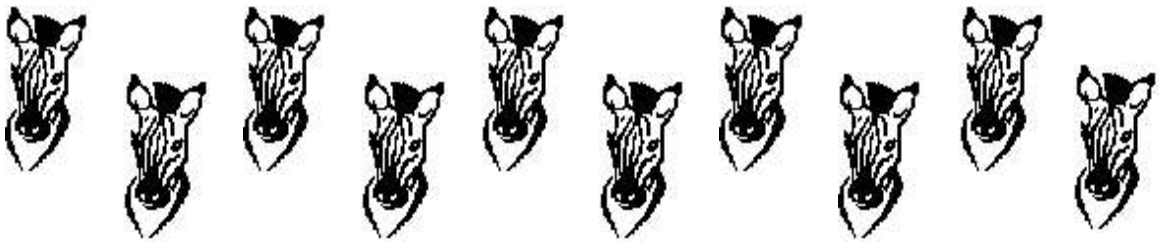

9

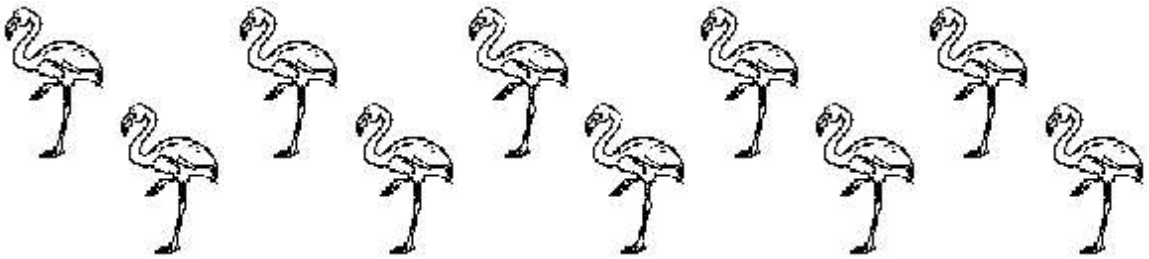

10

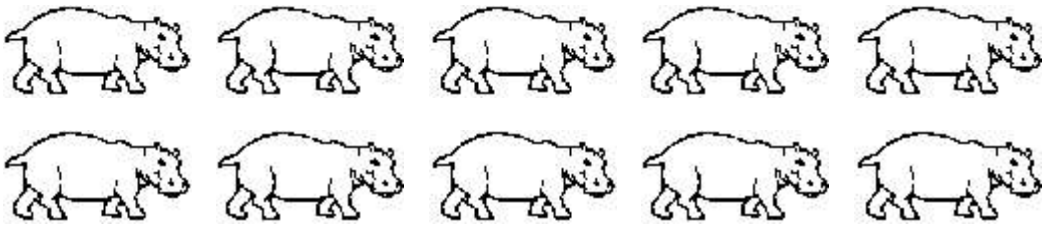