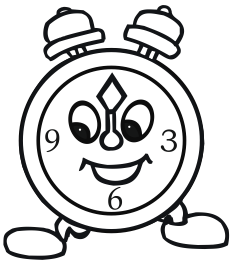

LEGGO L'OROLOGIO

Che ore sono?

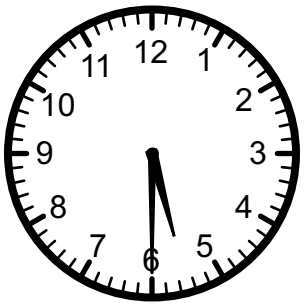

_____

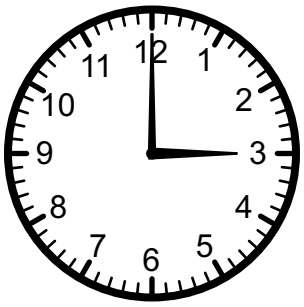

_____

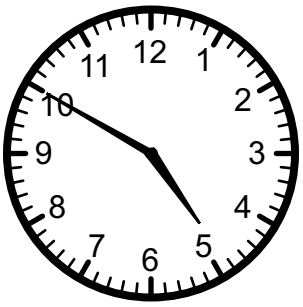

_____

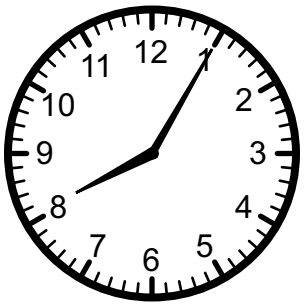

_____

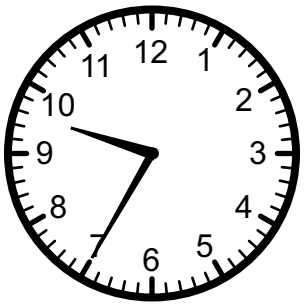

_____

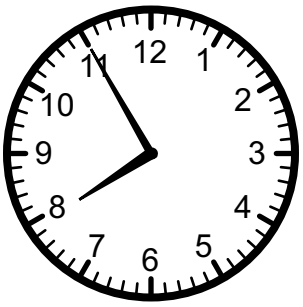

_____

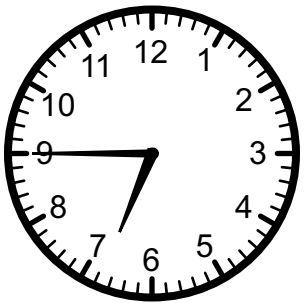

_____

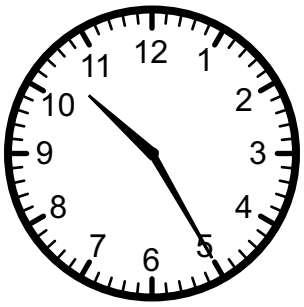

_____

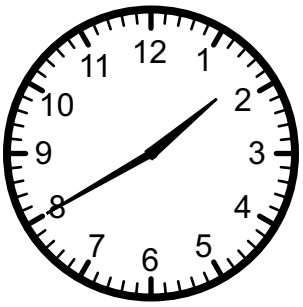

_____

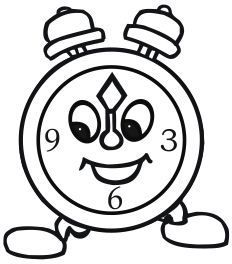

LEGGO L'OROLOGIO

Che ore sono?

SOLUZIONI

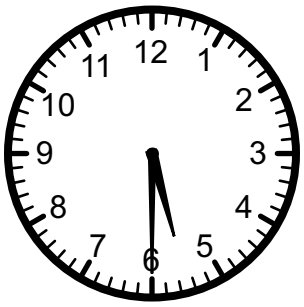

5:30

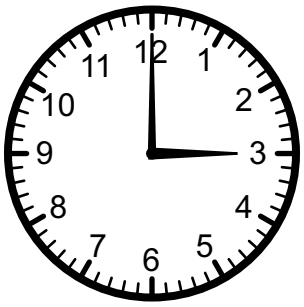

3:00

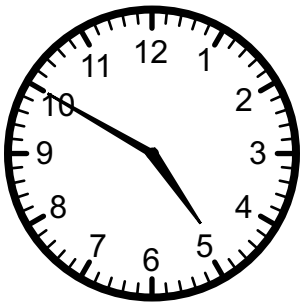

4:50

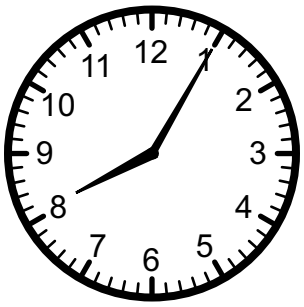

8:05

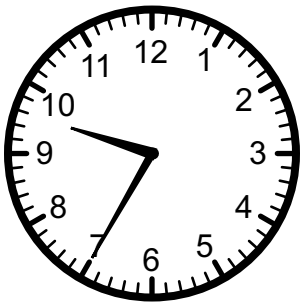

9:35

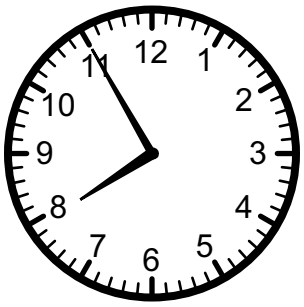

7:55

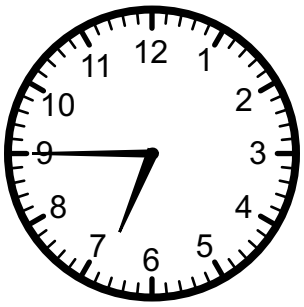

6:45

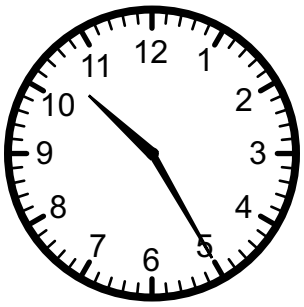

10:25

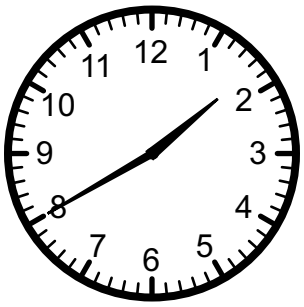

1:40